Answer the multiplication questions.

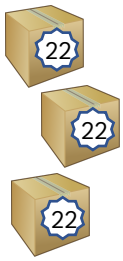

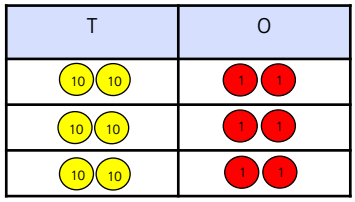

There are 22 cartons of drink in each box.
How many drinks are there in 3 boxes?

| | T | O | | | |
|---|---|---|---|---|---|
| | 2 | 2 | | | |
| x | | 3 | | | |
| | | 6 | (3 | x 2 | ) |
| | 6 | 0 | (3 | x 20 | ) |
| | | | | | |

Use this method to solve
36 x 5

| | T | O | | | |
|---|---|---|---|---|---|
| | | | | | |
| | | | | | |
| | | | | | |
| | | | | | |
| | | | | | |

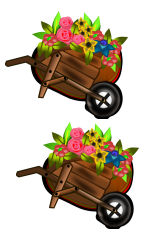

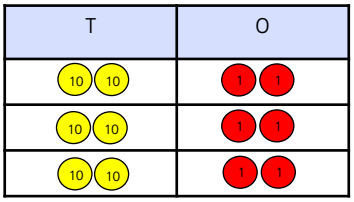

There are 31 flowers in one cart.
How many flowers are there in 2 carts?

| | T | O | | | |
|---|---|---|---|---|---|
| | 3 | 1 | | | |
| x | | 2 | | | |
| | | 2 | (2 | x 1 | ) |
| | 6 | 0 | (2 | x 30 | ) |
| | | | | | |

Use this method to solve
38 x 3

| | T | O | | | |
|---|---|---|---|---|---|
| | | | | | |
| | | | | | |
| | | | | | |
| | | | | | |
| | | | | | |

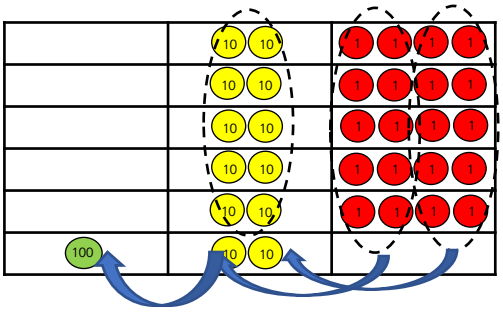

Use place value counters to calculate 5 x 24.

| | | | | | |
|---|---|---|---|---|---|
| | 2 | 4 | | | |
| | x | 5 | | | |
| | 2 | 0 | (5 | x 4 | ) |
| 1 | 0 | 0 | (5 | x 20 | ) |
| | | | | | |

Use this method to solve
47 x 3

| | | | | | |
|---|---|---|---|---|---|
| | | | | | |
| | | | | | |
| | | | | | |
| | | | | | |
| | | | | | |

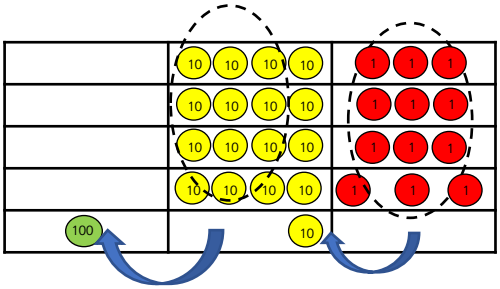

Use place value counters to calculate 4 x 43.

| | | | | | |
|---|---|---|---|---|---|
| | 4 | 3 | | | |
| | x | 4 | | | |
| | 1 | 2 | (4 | x 3 | ) |
| 1 | 6 | 0 | (4 | x 40 | ) |
| | | | | | |

Use this method to solve
56 x 2

| | | | | | |
|---|---|---|---|---|---|
| | | | | | |
| | | | | | |
| | | | | | |
| | | | | | |
| | | | | | |